Q1.

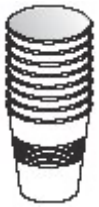

Plastic cups are sold in packs of 8

Amir needs 27 cups.

How many packs must he buy?

packs

1 mark

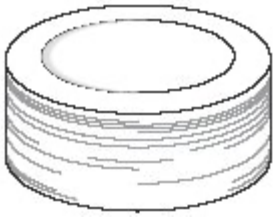

There are 30 paper plates in a pack.

Amir buys 2 packs.

He uses 37 plates.

How many plates are left?

plates

1 mark

Q2.

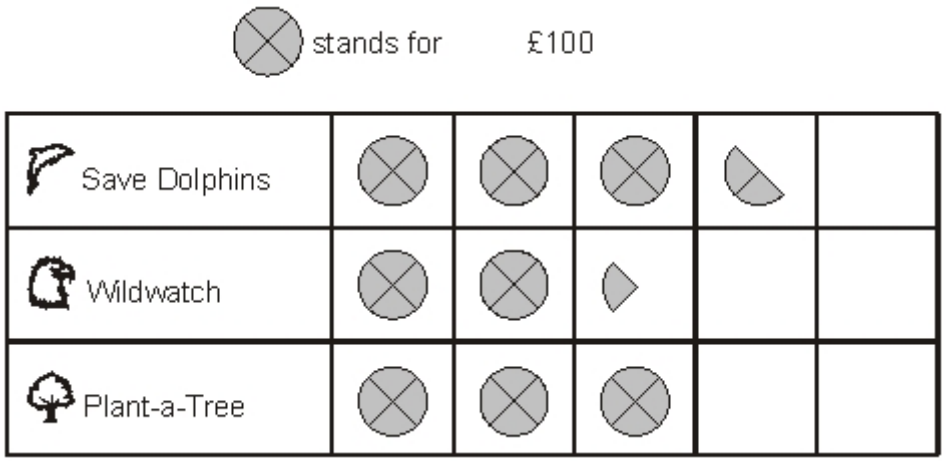

Park School collects money for three charities.

This pictogram shows how much they have collected.

How much more have they collected for Save Dolphins than Plant-a-Tree?

£

1 mark

The target for Wildwatch is £500

How much **more** money do they need to collect for Wildwatch?

£

1 mark

How much money have they collected altogether, rounded **to the nearest hundred pounds**?

£

1 mark

Mark schemes

Q1.

(a) 4

1

(b) 23

1

[2]

Q2.

(a) £50

1

(b) £275

1

(c) £900

1

[3]